MATH DETECTIVES
CRIME SCENE INVESTIGATION

The fate of the Earth is in your hands. You work for an undercover government agency who keeps track off all the aliens here on Earth. Last night an alien broke into your secret facility and stole the deadly ray gun - this ray gun could destroy the world. Your job is to find out which of the aliens below stole the gun and then stop them before they can use it.

One of the eight aliens below committed the crime and the galactic police need your help to find out who.

THE ALIENS

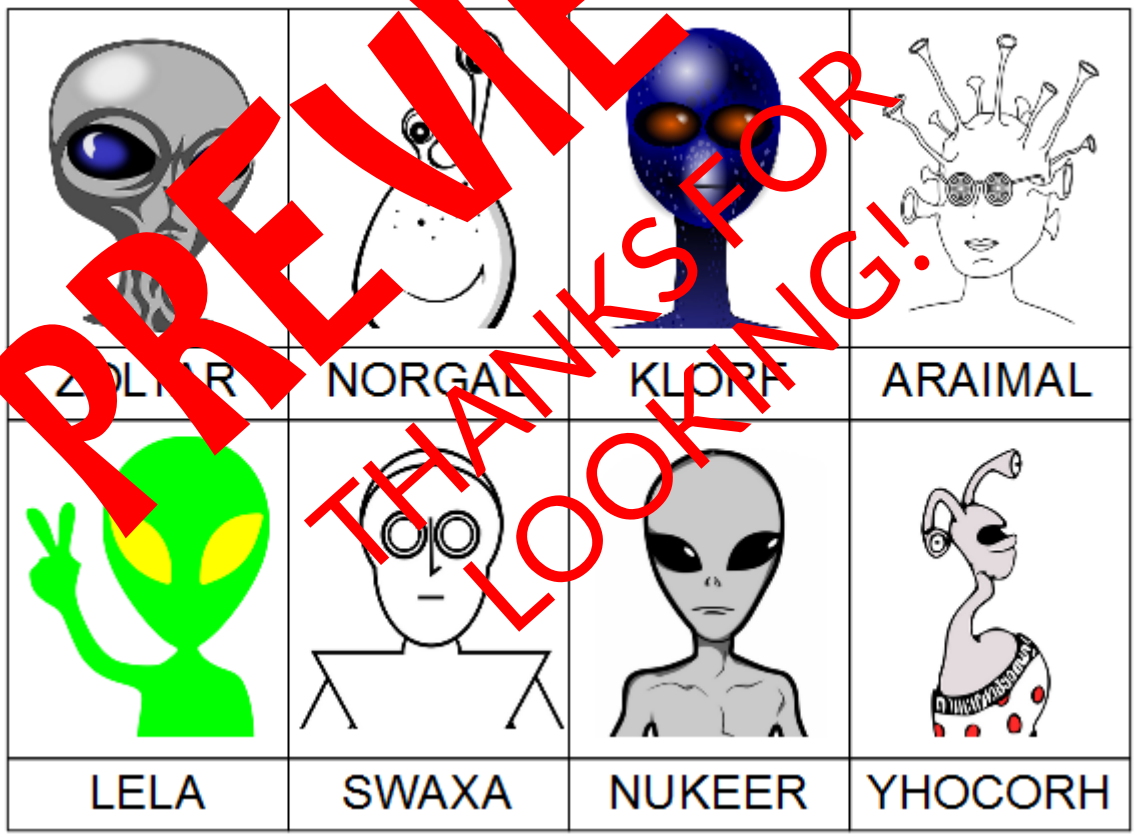

YOUR TEAM HAS FOUND 4 CLUES WHICH ARE ON THE NEXT PAGES.

AFTER YOU HAVE SOLVED EACH CLUE COME BACK HERE TO CROSS ALIENS OFF THE SUSPECT LIST UNTIL YOU HAVE FOUND THE CRIMINAL

PREVIEW
THANKS FOR LOOKING!

CLUE 1: HIDDEN MESSAGE

An unknown alien rushes into the room waving its arms around. You think it wants to tell you something about the aliens, but the problem is this alien can't speak English, it speaks in a funny math language. To be able to translate the aliens message you will need to first solve the questions it asks you below.

Solve the problems, then fill in the message spaces with the letters that match the correct answers to read the secret message. This will let you cross off two aliens from the suspect list.

A 4X5 ____	B 7X7 ____	C 2X7 ____	D [illegible] ____	E 7X8 ____	F 3x5 ____
G 2X9 ____	H 6X6 ____	I 2X[illegible] ____	J 4X4 ____	K 3X4 ____	L 3x8 ____
M 6X7 ____	N 5X[illegible] ____	O [illegible]6 ____	P 9X9 ____	R 4X8 ____	S 9x8 ____
T 9X5 ____	U 7X[illegible] ____	W 3X9 ____	Y 6x[illegible] ____		

PREVIEW
THANKS FOR LOOKING!

____ ____ ____ ____ ____ ____ ____ ____ ____ ____
21 35 32 8 25 18 45 36 56

____ ____ ____ ____ ____ ____ ____ ____ ____ ____
32 30 49 49 56 32 48 45 36 56

____ ____ ____ ____ ____ ____ ____ ____ ____ ____ ____ ____
20 24 8 56 25 72 14 20 24 24 56 21

____ ____ ____ ____ ____ ____ ____ ____ ____ ____ ____ ____
12 24 30 32 15 20 25 21 24 56 24 20

____ ____ ____ ____ ____ ____ ____ ____ ____ ____
27 56 32 56 20 45 45 36 56

____ ____ ____ ____ ____ ____ ____ ____ ____ ____ ____ ____ ____
72 81 20 14 56 16 20 42 81 20 32 45 48

Since these aliens couldn't of committed the robbery, cross them off your suspect list.

CLUE 2: ALIEN SPACE SHIPS

You have confiscated the space-ships of all the aliens. The ray-gun can be broken into parts for easy transport but would still take up a large amount of space. After scanning the ships you can see the amount of room each ship has available for carrying extra cargo. The two ships with the least amount of space wouldn't be big enough to fit the ray gun.

Which two spaceships have the smallest amount of total square area inside?
(TOTAL SQUARE AREA IS ONLY THE WHITE INSIDE PART OF THE SHIPS)

Hint: To calculate area you can either **count the number of squares** in each ship **OR** break the area up into parts and multiple length x width for each part.

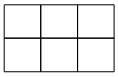

e.g. has an area of 6 squares
x 2 = 6
length x (width)

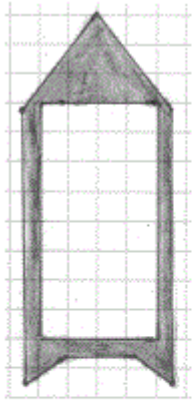

Zoltars Ship
Amount of squares (area):
_____

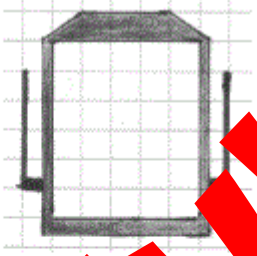

Norgs Ship
Amount of squares (area):
_____

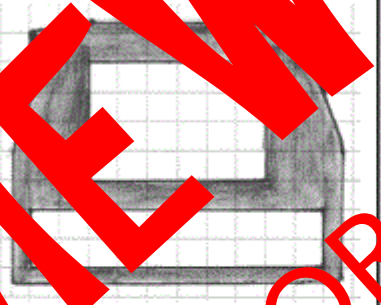

Klorfs Ship
Area:
_____

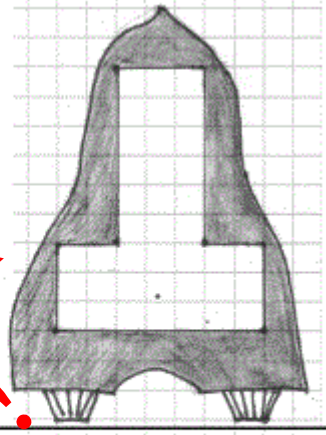

Arimals Ship
Area:
_____

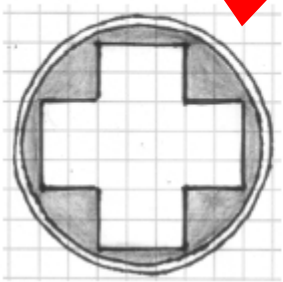

Lelas Ship
Area:
_____

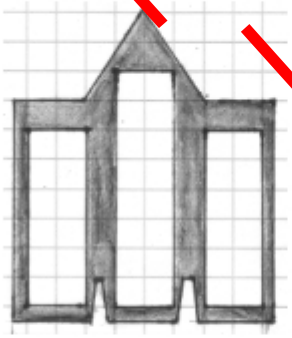

Swaxas Ship
Area:
_____

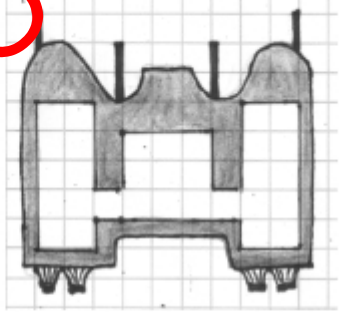

Nukeers Ship
Area:
_____

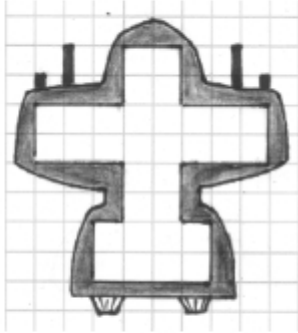

Yhocorhs Ship
Area:
_____

Which 2 alien ships had the smallest area? Cross these aliens off your suspect list

PREVIEW
THANKS FOR LOOKING!

CLUE 3: SPACE TRAVEL

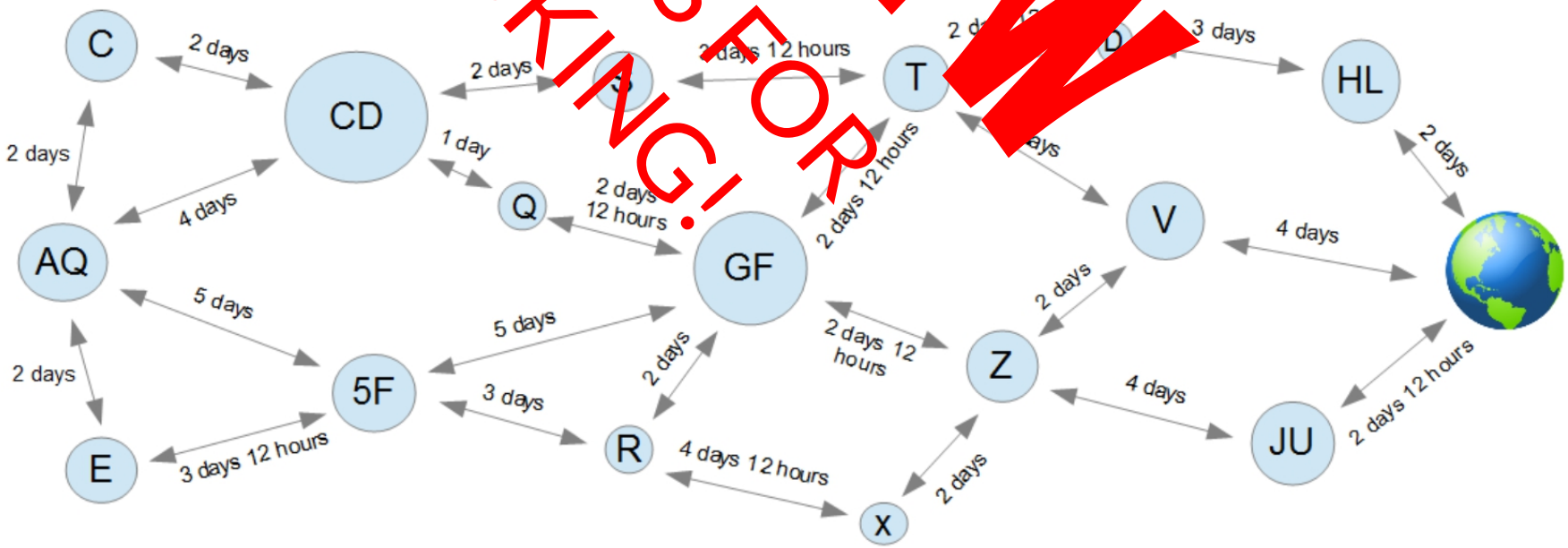

The aliens all travelled vast distances to get to Earth. The galactic [illegible] have found out which route the aliens took to get to Earth and when they left their home planet, but they need your help to find out when they arrived on Earth. [illegible] un was stolen on the 24th of November, so any alien which arrived after this date must be innocent.

CROSS ANY ALIENS WHO ARRIVED [illegible] TER 24th NO[illegible]EMBER OFF THE SUSPECT LIST

(Hint: Just add the travel times between the planets, e.g. To go f[illegible] plan[illegible] – JU – Earth is (4 days + 2 days 12hours = 6days 12hours or 6.5days).

ALIEN	TRAVEL ROUTE	[illegible]NGT[illegible] JOURNEY	LEAVING TIME (all left at 12am, start of the day)	ARRIVAL AT EARTH
ZOLTAR	X→Z→V→EARTH		14th November:	
NORGAL	S→T→V→EARTH		7th November:	
KLORF	D→HL→EARTH		16th November:	
ARAIMAL	C→CD→Q→GF→Z→V→EAR[illegible]H		12th November:	
LELA	R→X→Z→JU→EA[illegible]H		9th November:	
SWAXA	E→5F→R→X→Z→V→[illegible]RTH		2nd November:	
NUKEER	5F→GF→Z→JU→E[illegible]RTH		[illegible]th November:	
YHOCORH	AQ→CD→S→T→V→EAR[illegible]H		[illegible]0th November:	

PREVIEW
THANKS FOR LOOKING!

CLUE 4: WHOSE GOT THE ENERGY?

All aliens on Earth wear a special energy converter which lets them be transformed so they appear to look like humans. Stealing the ray gun would have drained a large amount of energy from one of these converters. You determine that the alien who still has the most amount of energy charge left on their converter couldn't have committed the crime.

Which Alien has the most amount of charge on their converter?
(Hint – Shade in the fractions on the converters to help you compare)

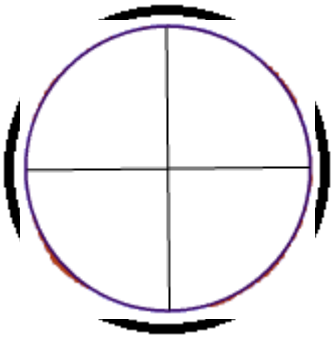

(Shade in the charge)

Zoltar converter charge is at $\frac{3}{4}$

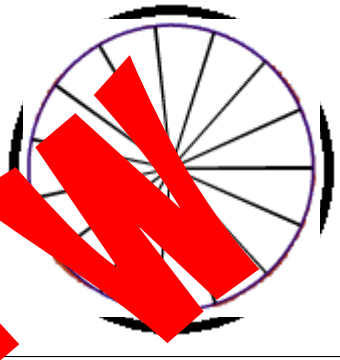

(Shade in the charge)

Lela converter charge is at $\frac{10}{15}$

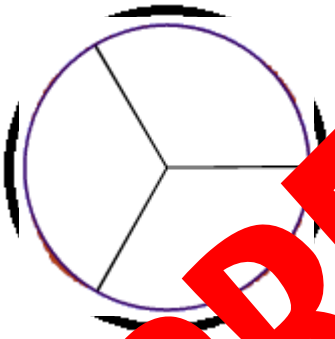

(Shade in the charge)

Morgal converter charge is at $\frac{2}{3}$

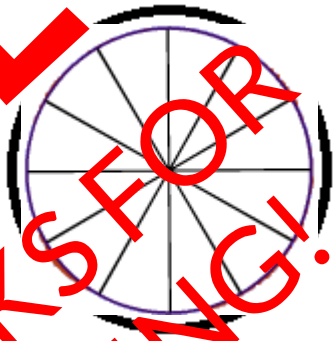

(Shade in the charge)

Swaxa converter charge is at $\frac{10}{12}$

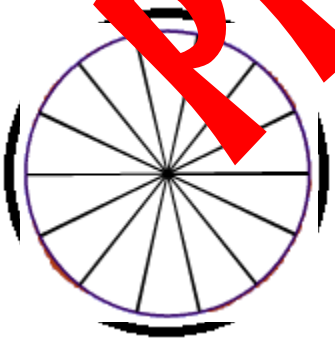

(Shade in the charge)

Klorf converter charge is at $\frac{9}{14}$

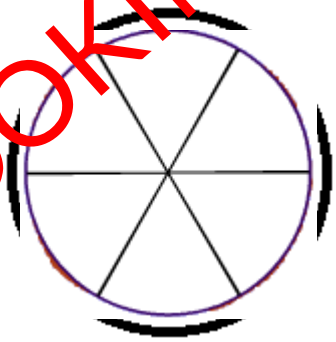

(Shade in the charge)

Nukeer converter charge is at $\frac{4}{6}$

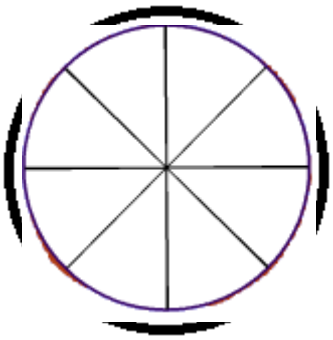

(Shade in the charge)

Araimal converter charge is at $\frac{5}{8}$

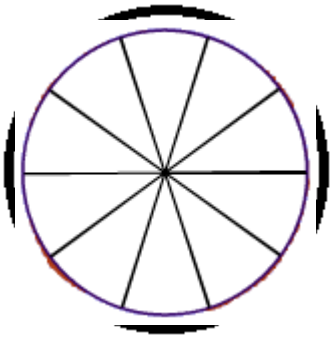

(Shade in the charge)

Yhocorh converter charge is at $\frac{5}{10}$

Cross the alien with the most amount of energy off your suspect list

PREVIEW
THANKS FOR LOOKING!

EXTENSION ACTIVITY:

FIND THE RAY GUN

Well done commander, you found which alien committed the crime!

You look over to the alien and he snarls at you. "You were better then I thought, but if you arrest me you will never find the ray-gun, you would need to be able to fly my spaceship for that and it has a special code which only I know." You smile to yourself and whisper back to the alien, "Breaking codes is what I do best."

After arriving at the alien's ship you look down at command center – you need to enter the correct numbers into the right spots in order to fly the ship so you can retrieve the ray-gun.

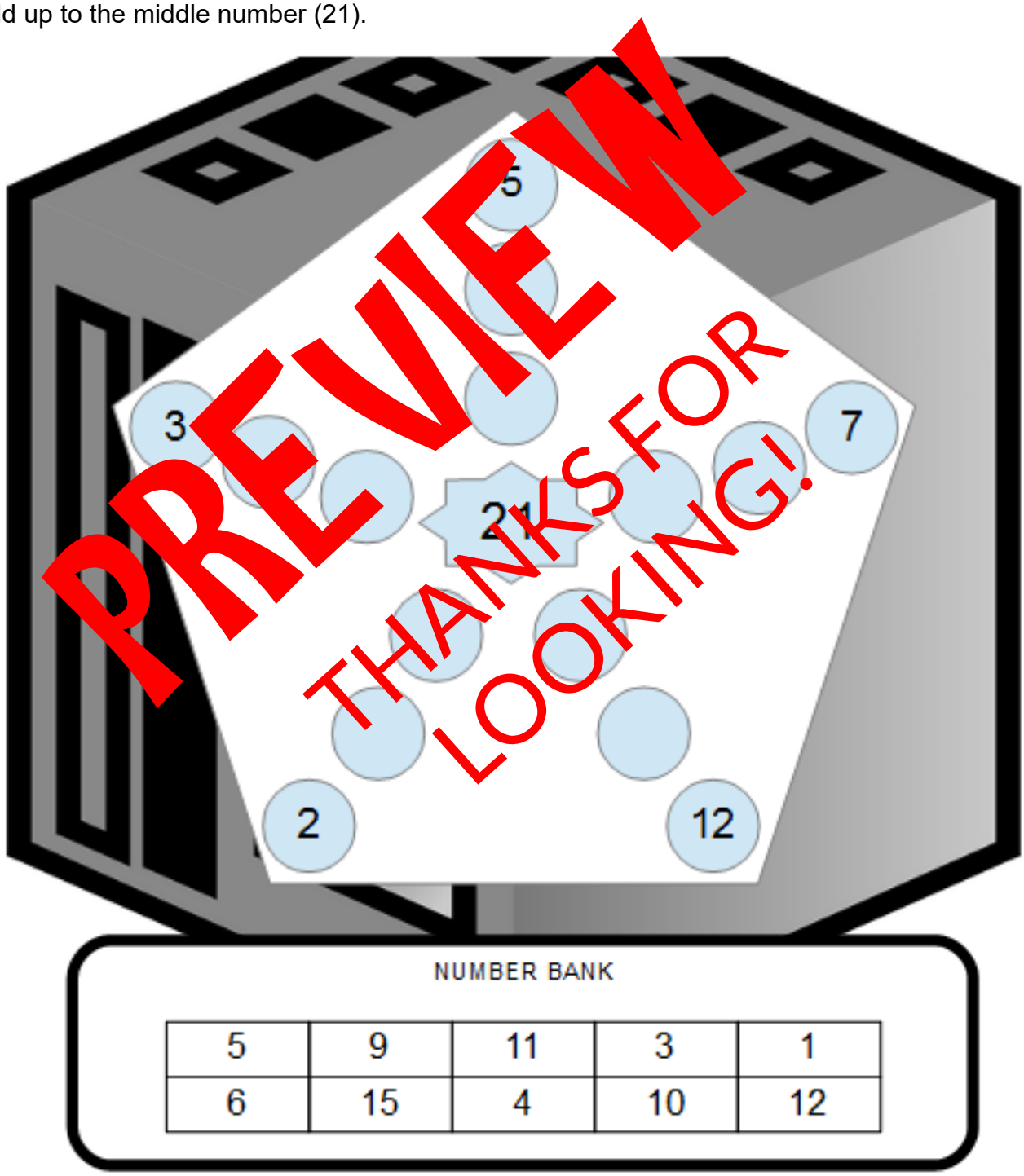

DIRECTIONS" Fill in each circle with a number from the number bank. Each number can only be used once. The three circles which connect to the middle star must have numbers which add up to the middle number (21).

5	9	11	3	1
6	15	4	10	12

PREVIEW
THANKS FOR LOOKING!

EXTENSION ACTIVITY 2:

FLY ANYWHERE

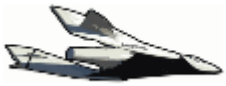

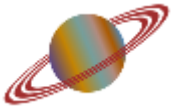

Draw a picture of your travels

Nice work, now you have an alien space ship which you can fly anywhere in the universe. Write a story about where you are going to go and what happens.

(Do you meet aliens, visit a new planet – what's it like, are you in a massive space battle or do you become queen or king of an far off alien planet? - it's up to you. Be creative as you can!)

PREVIEW

THANKS FOR LOOKING!